5.NBT Comparing Decimals on the Number Line

Task

a.

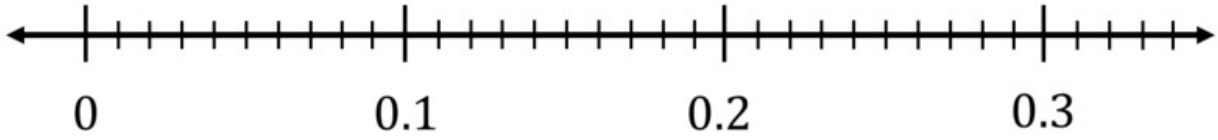

Which is greater, 0.1 or 0.01? Show the comparison on the number line.

b.

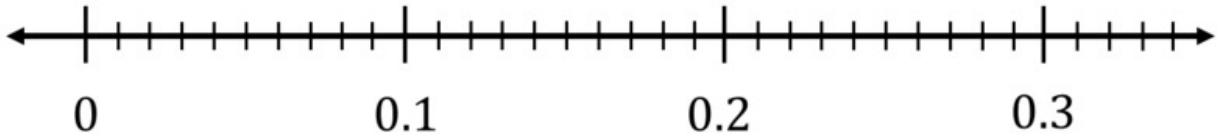

Which is greater, 0.2 or 0.03? Show the comparison on the number line.

c.

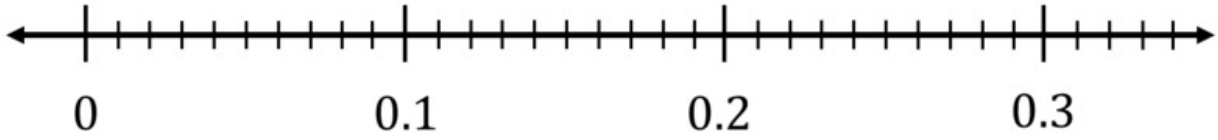

Which is greater, 0.12 or 0.21? Show the comparison on the number line.

d.

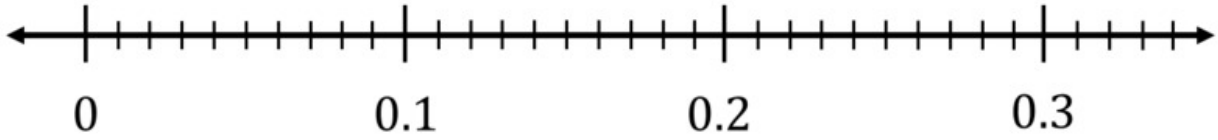

Which is greater, 0.13 or 0.031? Show the comparison on the number line.

5.NBT Comparing Decimals on the Number Line
Typeset May 4, 2016 at 23:21:11. Licensed by Illustrative Mathematics under a
Creative Commons Attribution-NonCommercial-ShareAlike 4.0 International License .