8.G Reflecting a rectangle over a diagonal

Task

a. Each picture below shows a rectangle with a line through a diagonal. For each picture, use the grid in the background to help draw the reflection of the rectangle over the line.

i.

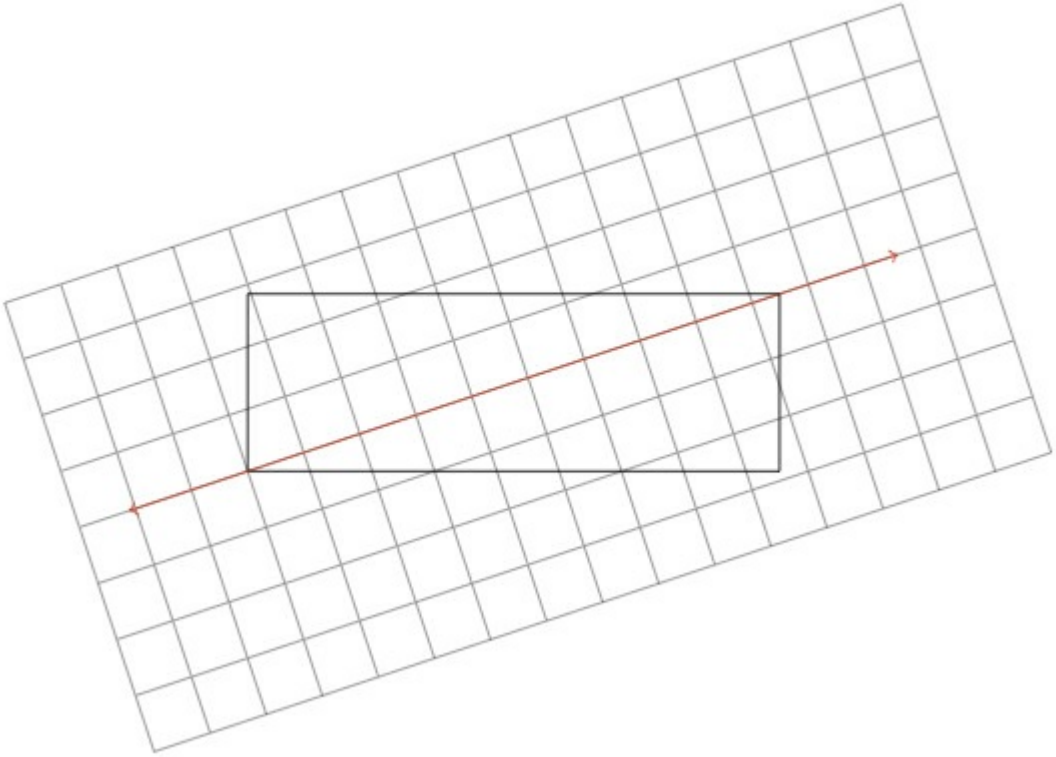

ii.

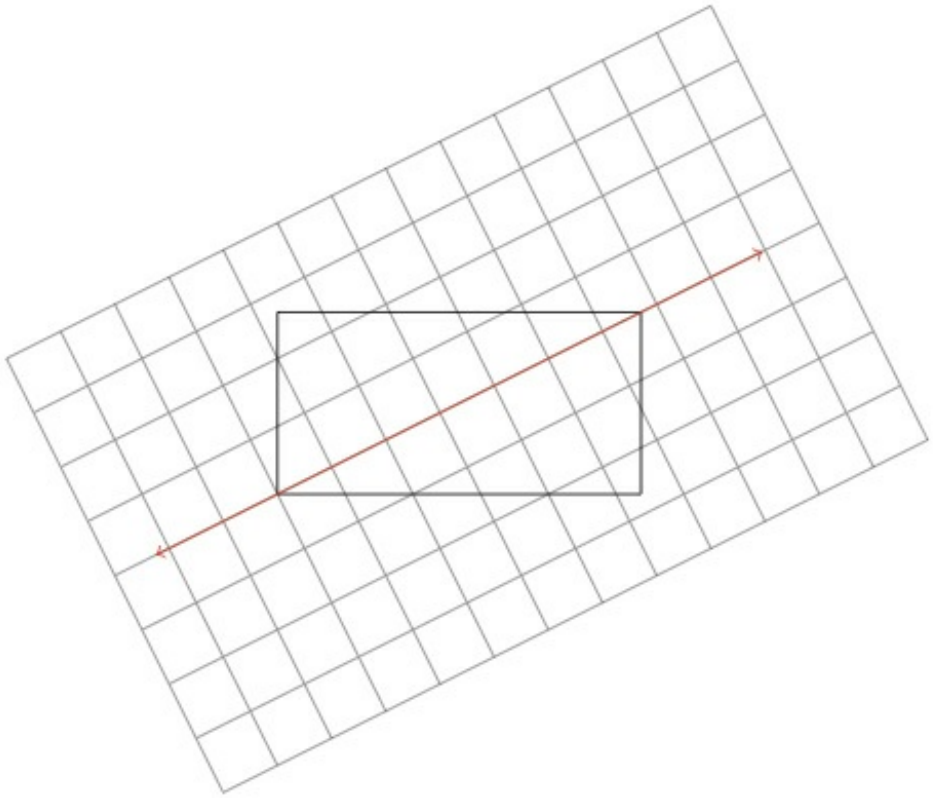

iii.

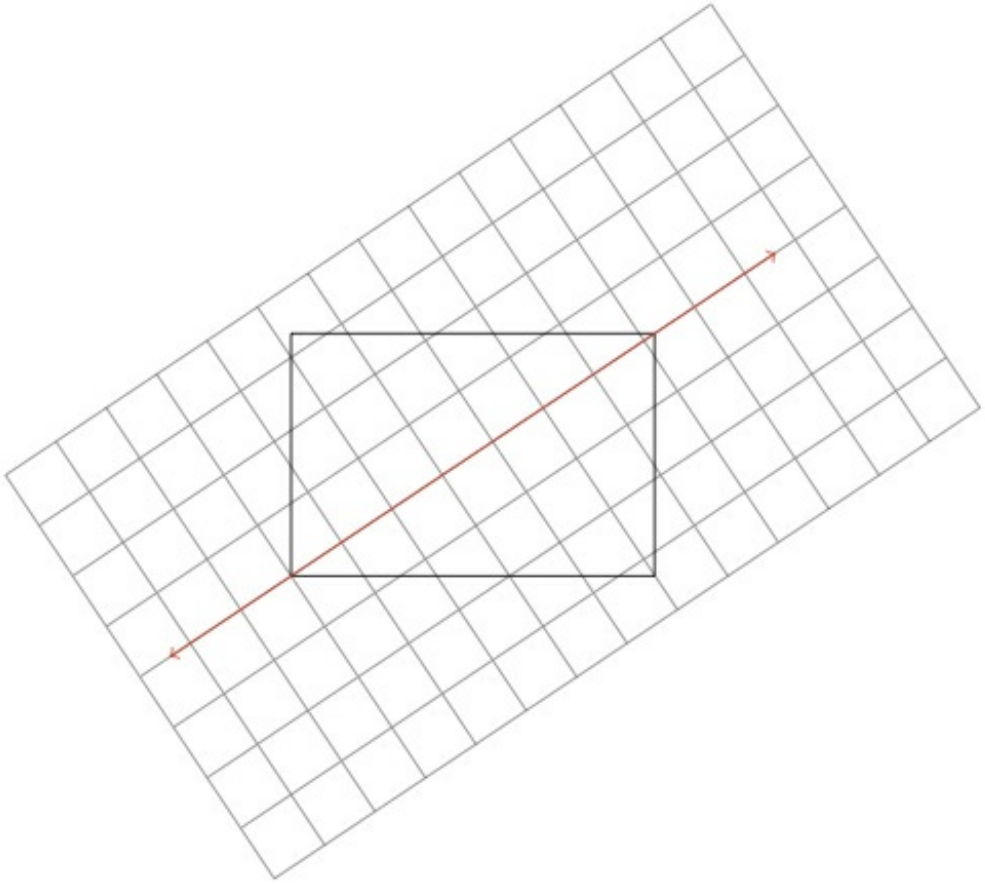

b. Suppose you have a rectangle where the line through the diagonal is a line of symmetry. Using what you know about reflections, explain why the rectangle must be a square.

8.G Reflecting a rectangle over a diagonal
Typeset May 4, 2016 at 22:57:34. Licensed by Illustrative Mathematics under a
Creative Commons Attribution-NonCommercial-ShareAlike 4.0 International License .