Teen Match

Materials: numeral cards (11 – 19), dot cards (11 - 19)

1.

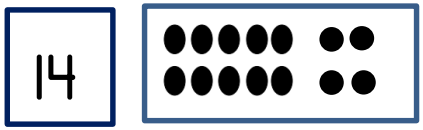

Work with a partner. Place the dot and numeral cards face up on the table. Take turns to find two matching cards.

2.

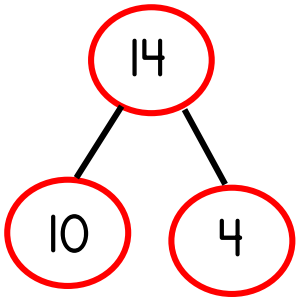

Write the number. Draw the dot card.

3. Draw a number bond and write two equations to match the cards.

4. Repeat with different pairs of matching cards.

14 = 10 + 4
10 + 4 = 14

© K-5MathTeachingResources.com

Teen Match

Number	Picture	Number Bond and Equations
		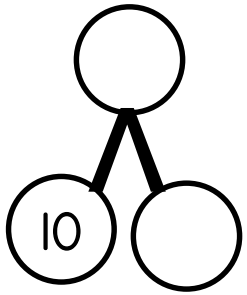 __ = 10 + __ 10 + __ = __
		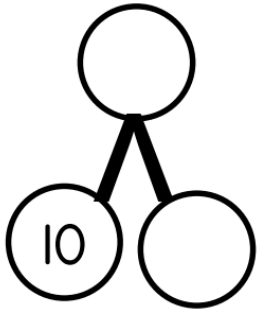 __ = 10 + __ 10 + __ = __
		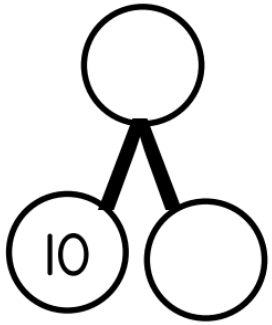 __ = 10 + __ 10 + __ = __

11	12	13
14	15	16
17	18	19

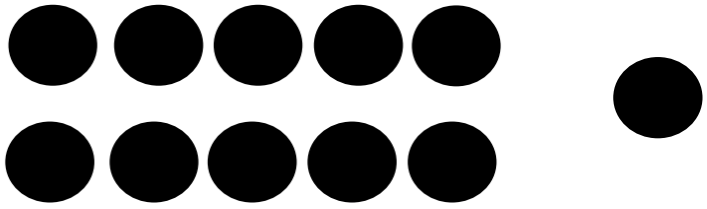

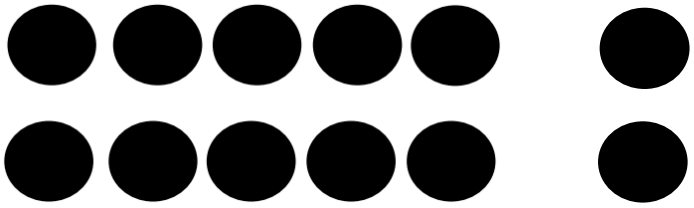

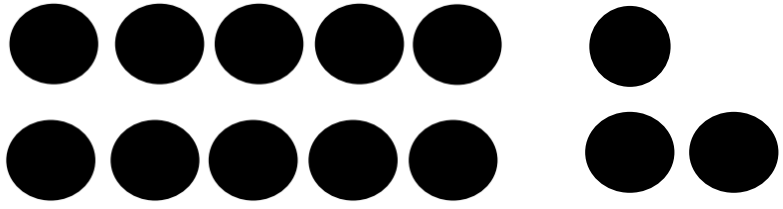

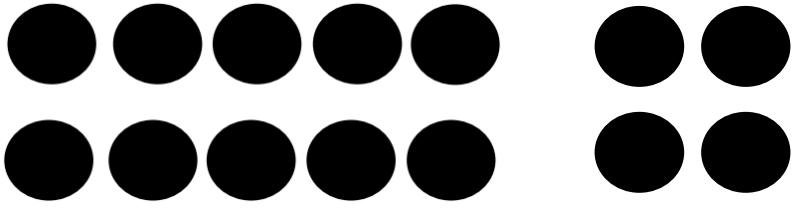

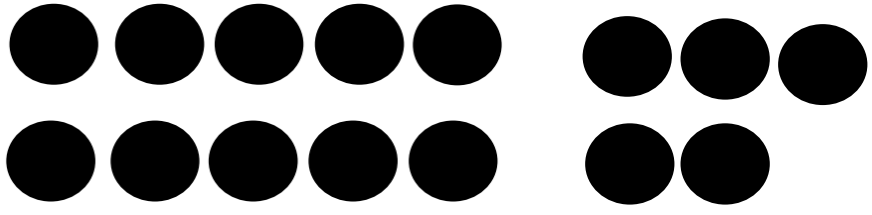

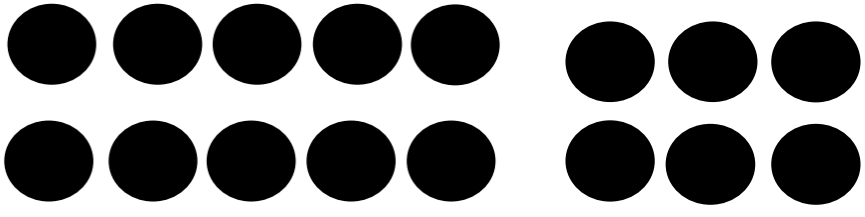

© K-5MathTeachingResources.com

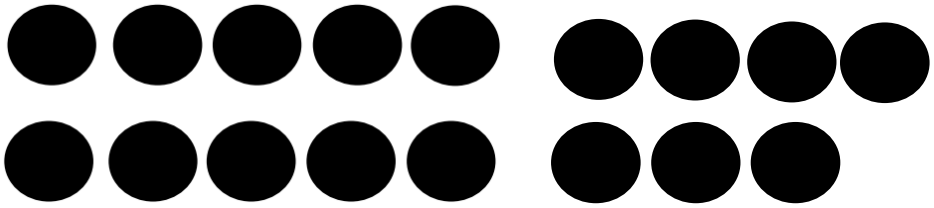

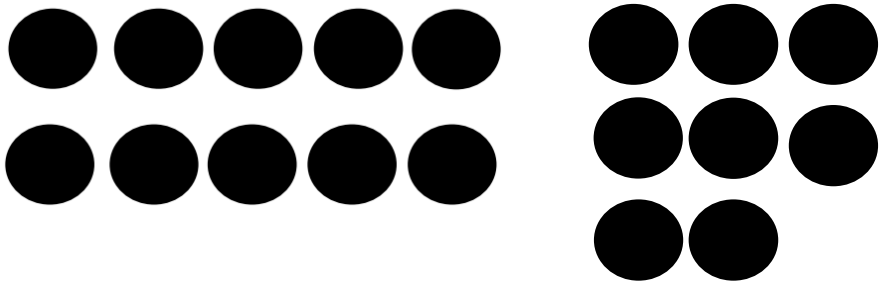

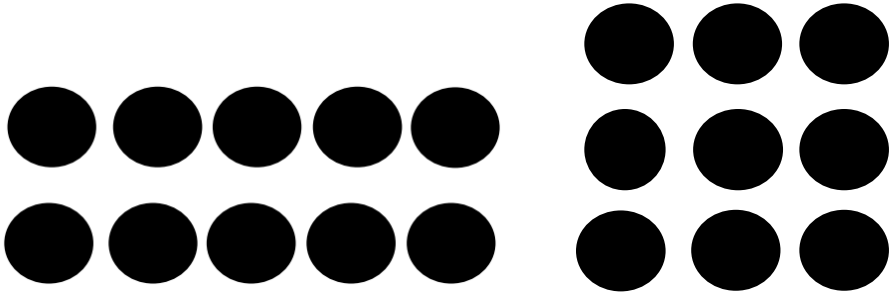

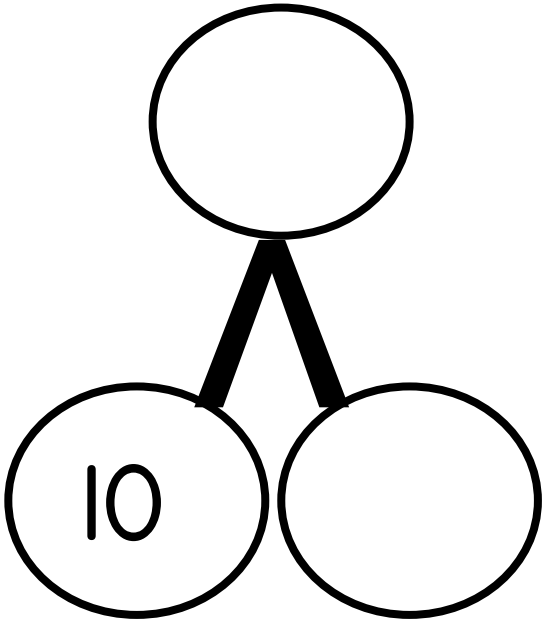

_____ = 10 + _____

10 + _____ = _____

© K-5MathTeachingResources.com